Identify angles

1 Complete the sentences.

Use the word bank to help you.

90	180	greater	less

a) A right angle is ☐ degrees.

b) An acute angle is _____ than ☐ degrees.

c) An obtuse angle is _____ than ☐ degrees but less than ☐ degrees.

2

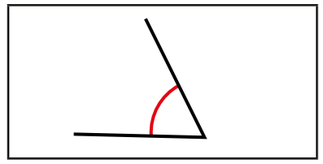

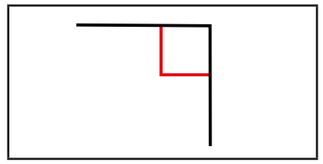

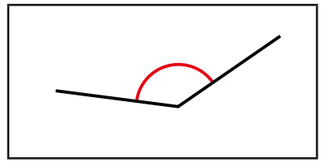

Match the angles to the labels.

right angle

acute angle

obtuse angle

3 Label the angles: acute, obtuse or right angle.

a)

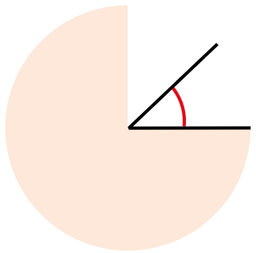

_____

b)

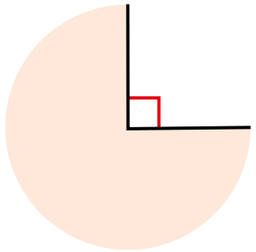

c)

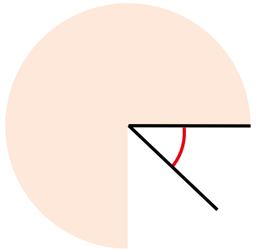

_____

d)

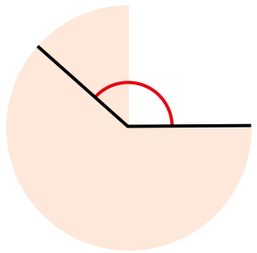

_____

e)

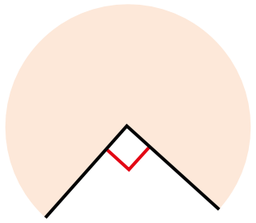

f)

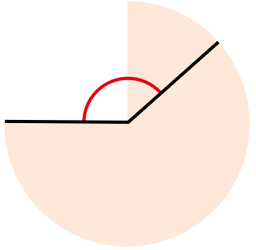

_____

4

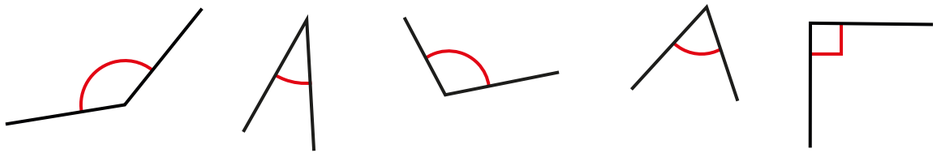

Tick all the acute angles.

© White Rose Maths 2020

5

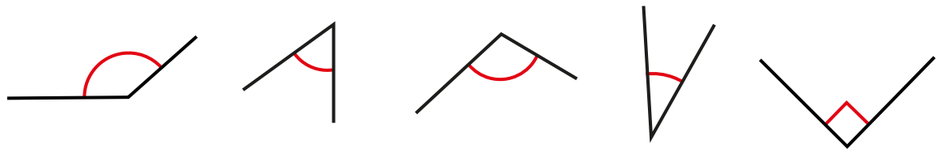

Tick all the obtuse angles.

6 Label the angles: acute, obtuse or right angle.

a)

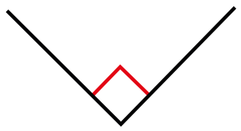

_____

b)

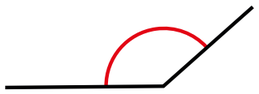

_____

c)

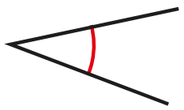

_____

d)

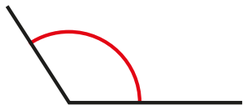

_____

7 Is the angle acute, obtuse or a right angle?

a) 35° _____

b) 99° _____

c) 90° _____

d) 89° _____

e) 121° _____

f) 179° _____

How do you know?

8

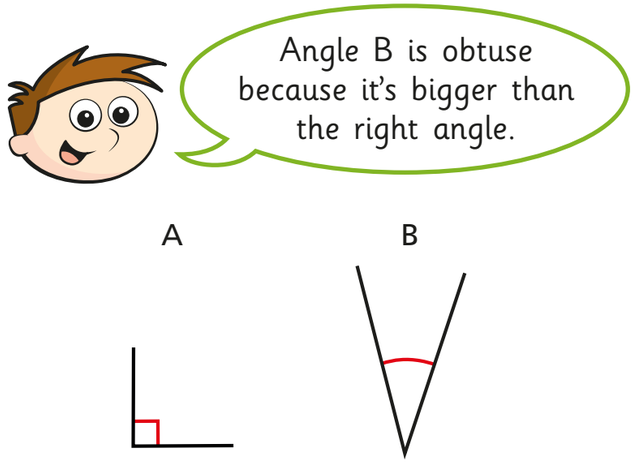

Do you agree with Teddy? _____

Explain your answer.

9 Are the statements always true, sometimes true or never true?

Explain your answer.

a) An obtuse angle is a greater turn than an acute angle.

_____

b) An acute angle is a greater turn than a right angle turn.

_____

c) If you turn through two acute angles you will have turned through an obtuse angle.

_____

© White Rose Maths 2020