Multiplication sentences using the × symbol

1 Complete the sentences.

a)

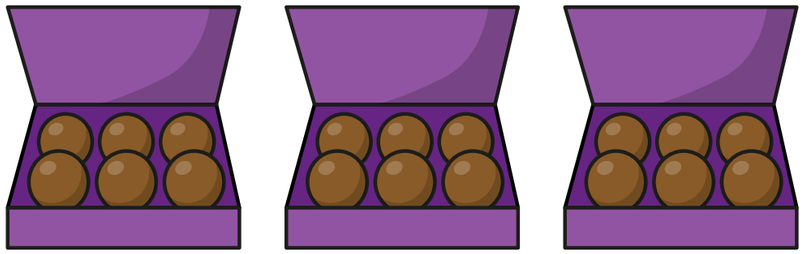

There are ☐ equal groups with ☐ in each group.

☐ + ☐ + ☐ = 18

☐ × ☐ = 18

b)

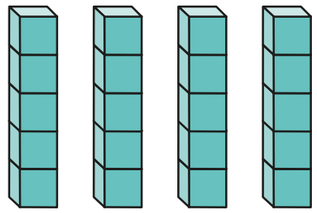

There are ☐ equal groups with ☐ in each group.

☐ + ☐ + ☐ + ☐ = 20

☐ × ☐ = 20

c)

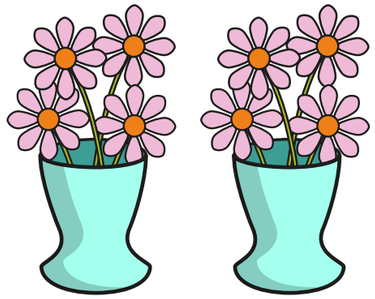

There are ☐ equal groups with ☐ in each group.

☐ + ☐ = 8

☐ × ☐ = 8

© White Rose Maths 2019

2 Complete the table.

The first one has been done for you.

Addition	Multiplication
2 + 2 + 2 + 2	4 × 2
5 + 5 + 5	
3 + 3 + 3 + 3 + 3	
	2 × 10

3 Complete the pattern.

5 × 2 = 5 + 5 = ☐

5 × 3 = 5 + 5 + 5 = ☐

5 × 4 = 5 + 5 + 5 + 5 = ☐

5 × 5 = _____ = ☐

What comes next?

4 The total is 16

What could the addition and multiplication be?

_____

_____

5 Use counters to help you complete the number sentences.

a) 3 × ☐ = 12

b) ☐ × 4 = 8

c) 2 × ☐ = 10

© White Rose Maths 2019