Compare and order angles

1

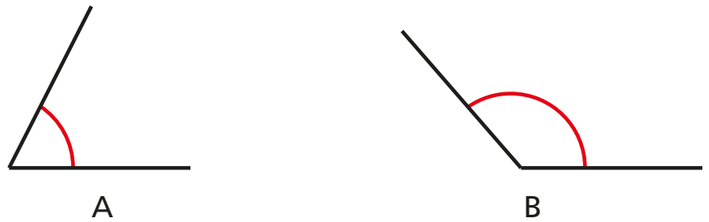

Here are two angles.

a) Which angle is obtuse? _____

b) Which angle is acute? _____

How do you know?

2

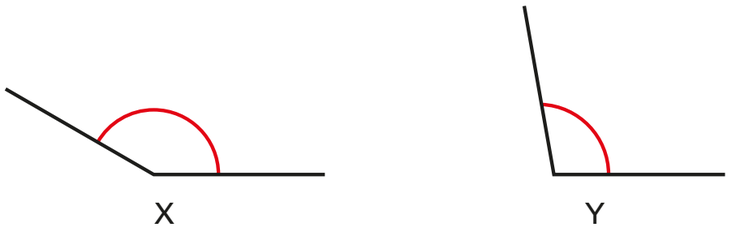

Here are two angles.

a) What type of angle is angle X? _____

b) What type of angle is angle Y? _____

c) Which angle is smaller? _____

How do you know?

3

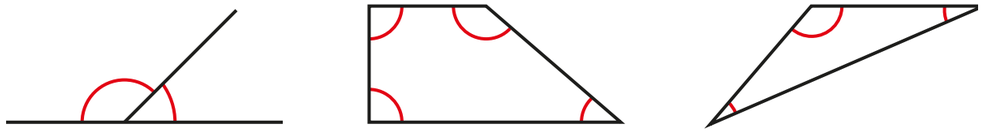

Circle the greatest angle in each diagram.

4

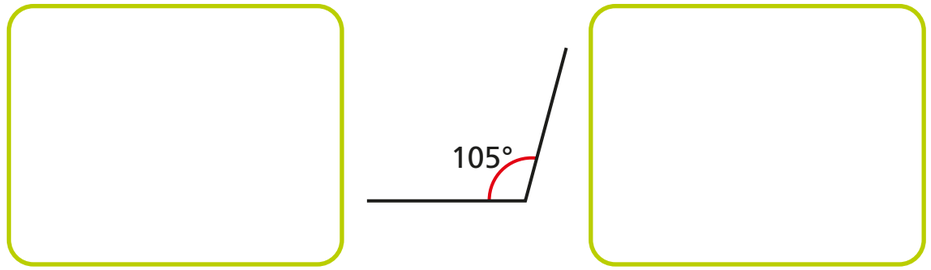

Here is an angle.

a) Draw a smaller angle than 105° in the box on the left.

b) Draw a greater angle than 105° in the box on the right.

c) Is this statement true or false?

The angles are in ascending order of size.

_____

Explain your answer.

5 Order the angles from greatest to smallest.

a)

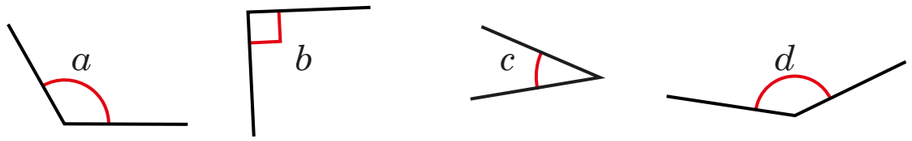

_____

© White Rose Maths 2020

b)

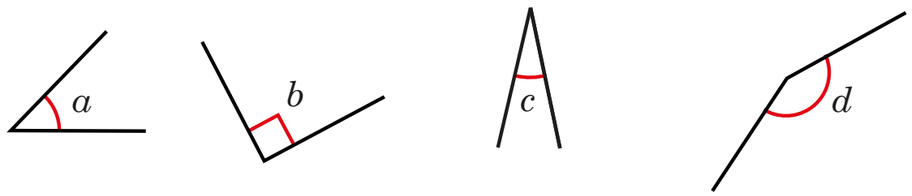

c)

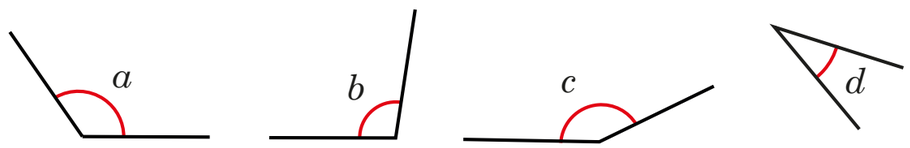

6

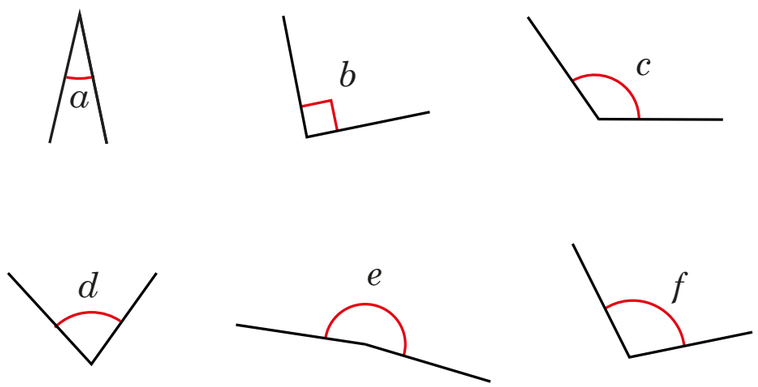

Compare and order the angles from smallest to greatest.

7

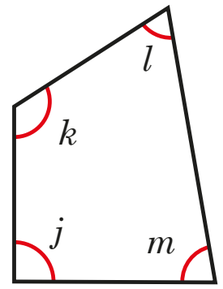

Four angles are labelled in the quadrilateral.

a) Which of the angles are acute angles? _____

b) Which of the angles are obtuse angles? _____

c) Write the angles in order of size, starting with the smallest.

_____

8

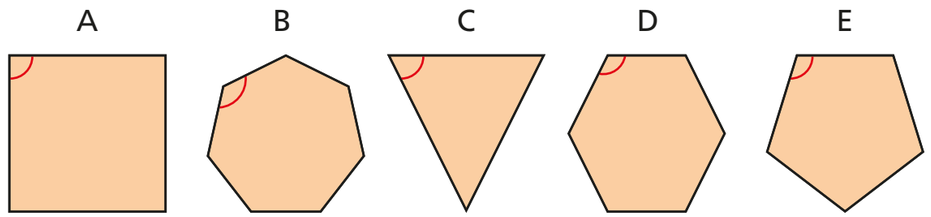

An interior angle is marked in each polygon.

Order the interior angles of the polygons from smallest to greatest.

_____

What do you notice about the number of sides a polygon has and the size of its interior angle?

© White Rose Maths 2020