Reasoning about 3D shapes

1

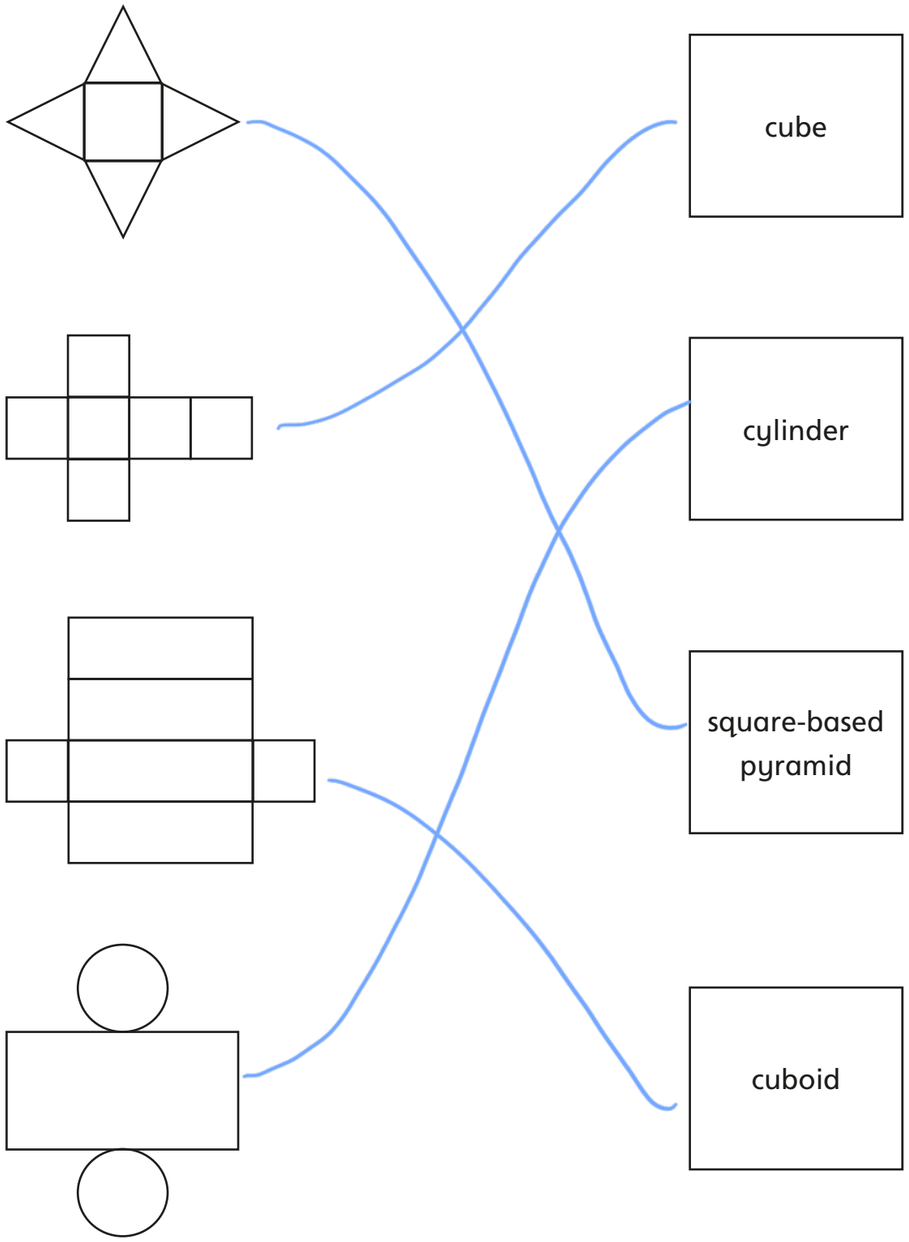

Match the net to the correct label.

2 Complete the sentences.

a) The faces of a cube are all square.

b) A square-based pyramid has 4 triangular faces and 1 square face.

c) The net of a cylinder is made up of 2 circles and a rectangle.

3

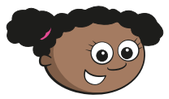

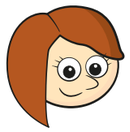

Whitney

The net of a cuboid is made up of 4 rectangles and 2 squares.

Rosie

The net of a cuboid is made up of 6 rectangles.

Who do you agree with? Circle your answer.

Whitney **Rosie** **both of them**

Explain your reasons.

Whitney is sometimes right if a cuboid has square faces. Rosie is always right as a square is a type of rectangle.

© White Rose Maths 2020

4

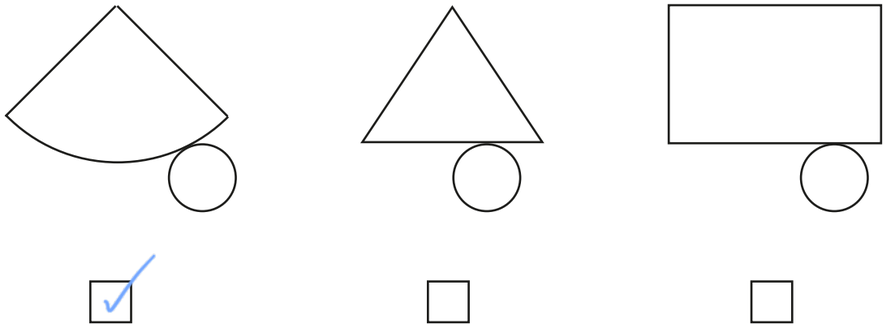

Tick the diagram that is the net of a cone.

Compare answers with a partner.

5 Draw the net for a triangular prism on the squared grid.

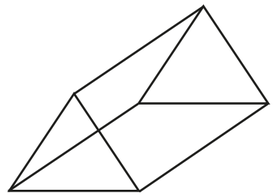

e.g.

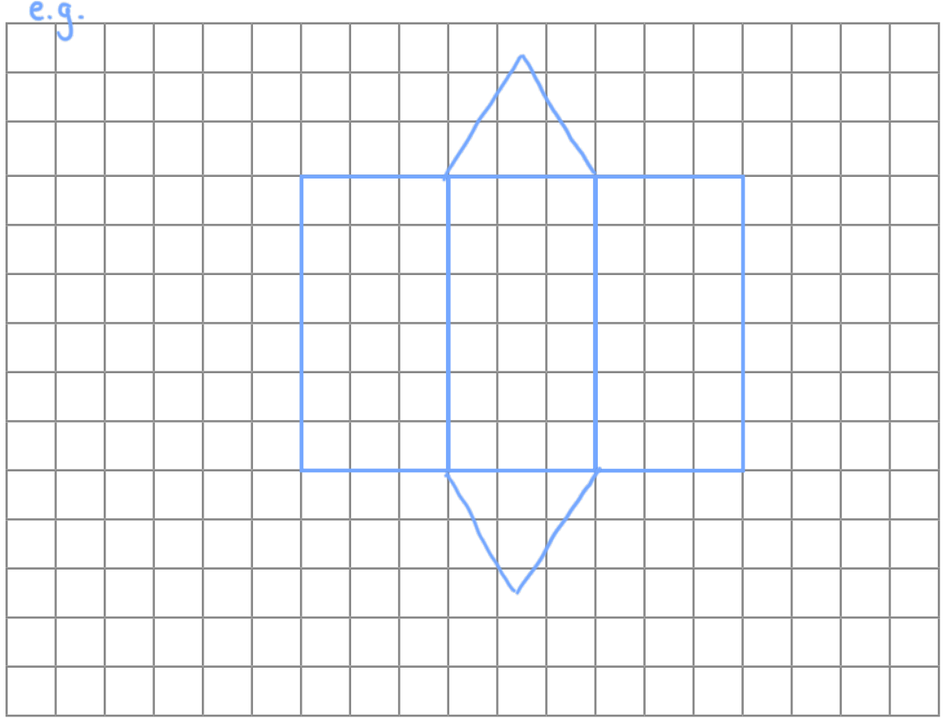

6

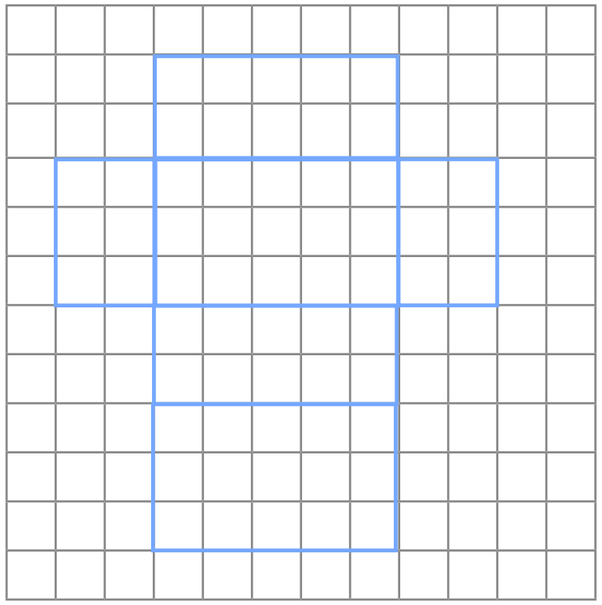

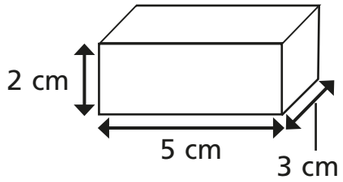

Draw an **accurate** net for this cuboid on the squared grid.

7 Draw two different cuboids on the isometric paper.

e.g.

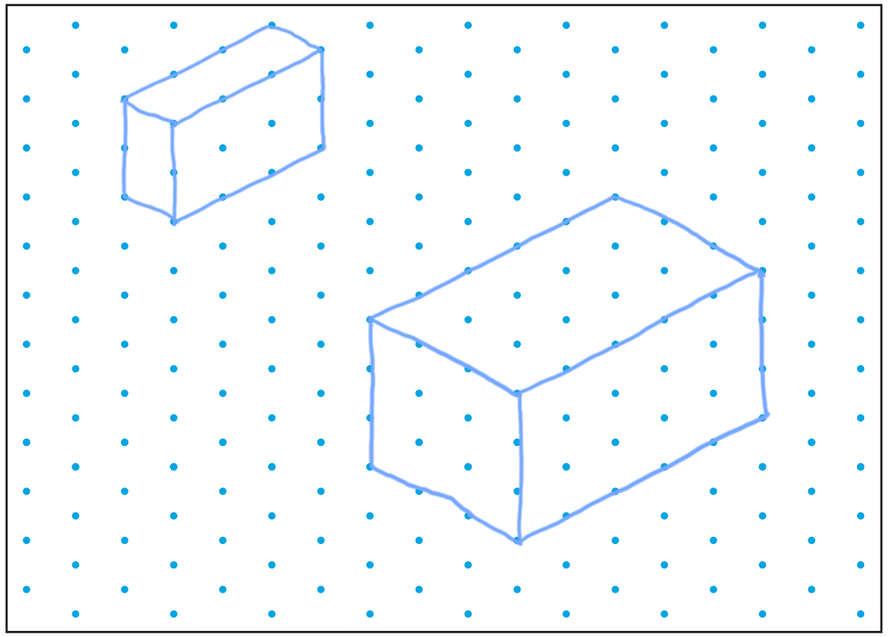

© White Rose Maths 2020