Year 2
Measurement

Name _____

1

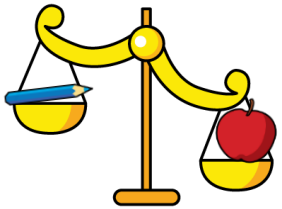

Complete the sentences.

The _____ is heavier.

The _____ is lighter.

1 mark

2 Match each image to the best unit of measure.

liquid in a 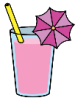	kilograms
height of a 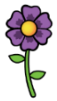	millilitres
mass of a 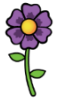	grams
mass of a 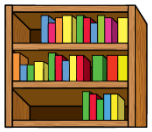	centimetres

2 marks

3

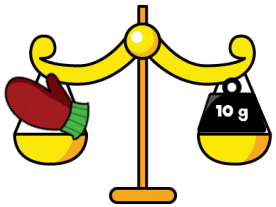

One glove weighs 10 g.

How much would a pair of gloves weigh?

_____ g

1 mark

How many gloves would weigh 70 g?

_____ gloves

1 mark

4

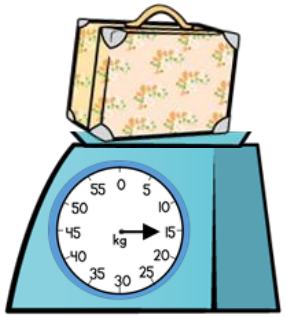

Complete the sentence.

Sam's suitcase weighs _____ kg.

1 mark

Sam puts extra items in his suitcase.

The extra items weigh 3 kg.

How much does Sam's suitcase weigh now?

_____ kg

1 mark

5

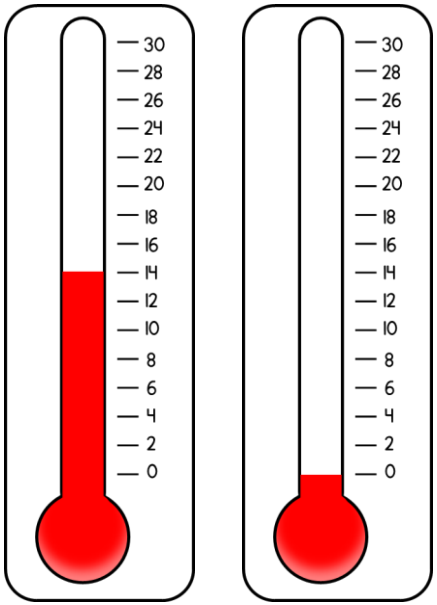

What was the temperature yesterday?

_____ °C

1 mark

Today, the temperature is 8 degrees warmer than it was yesterday.

Shade the thermometer to show this.

1 mark

6 A jar has a capacity of 50 ml.

A cup has a capacity of 5 ml.

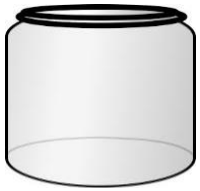

50 ml

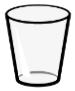

5 ml

Jack uses the cup to fill the jar.

How many cups does Jack use?

_____ cups

1 mark

7

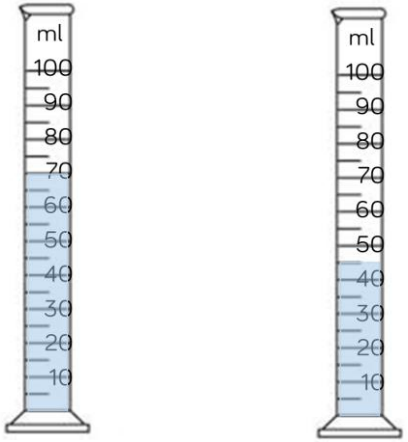

How much water is in each container?

_____ ml _____ ml

2 marks

Circle how confident you feel with measurement.

1	2	3	4	5
Not confident				Very confident