Equivalent lengths – mm and cm

1 There are 10 millimetres (mm) in 1 centimetre (cm).

Use the bar models to complete the sentences.

1 cm
10 mm

a)

1 cm	1 cm	1 cm
10mm	10mm	10mm

There are 30 mm in 3 cm.

b)

1 cm	1 cm	1 cm	1 cm	1 cm	1 cm	1 cm
10mm	10mm	10mm	10mm	10mm	10mm	10mm

There are 70 mm in 7 cm.

c)

1cm	1cm	1cm	1cm
10 mm	10 mm	10 mm	10 mm

There are 40 mm in 4 cm.

2 Match the equivalent lengths.

1 cm 3 mm	3 cm 1 mm	30 mm	33 mm	30 cm
300 mm	13 mm	31 mm	3 cm 0 mm	3 cm 3 mm

3

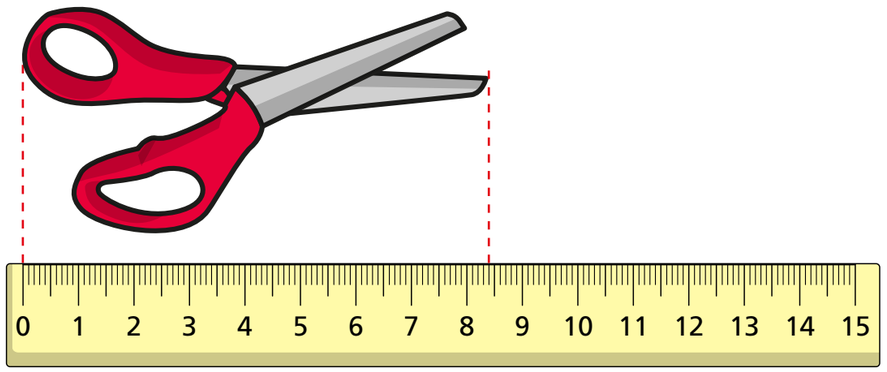

How long are the scissors?

The scissors are 8 cm and 4 mm long.

The scissors are 84 mm long.

© White Rose Maths 2019

4 Find three items in your classroom.

Measure them and complete the table.

One has been done for you.

Item	Length in cm and mm	Length in mm
toy car	9 cm 6 mm	96 mm

5

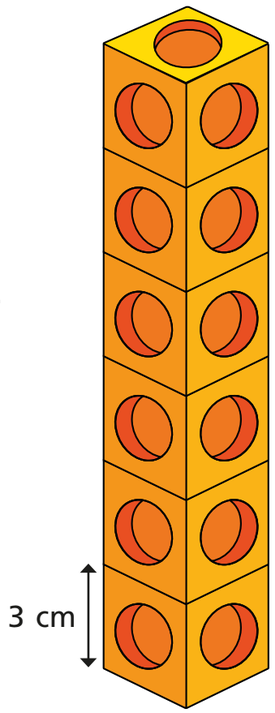

Filip and Kim are building towers using cubes.

Each cube is 3 cm high.

a) Filip uses 6 cubes.

How tall is Filip's tower?

Give your answer in millimetres.

Filip's tower is 180 mm tall.

b) Kim's tower is 300 mm tall.

How many cubes does she use?

Kim uses 10 cubes.

6 Complete the bar models.

a)

62 mm	
6 cm	2 mm

b)

4 mm	
0 cm	4 mm

c)

301 mm	
30 cm	1 mm

d)

310 mm	
30 cm	10 mm

© White Rose Maths 2019