Related facts

1

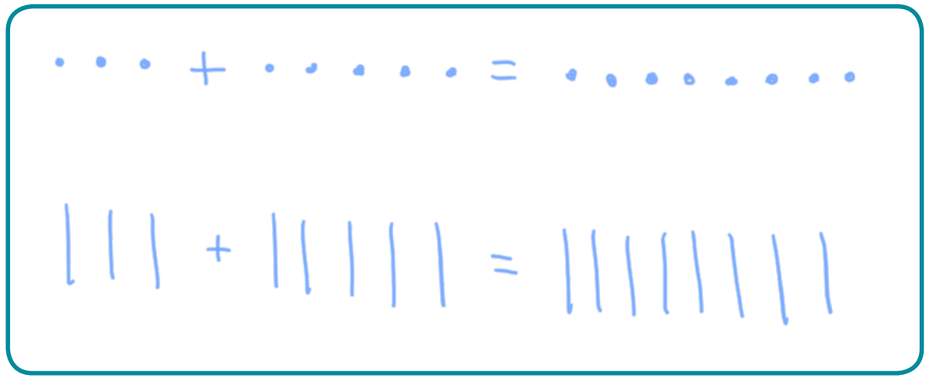

Use base 10 to show that 3 + 5 = 8 and 30 + 50 = 80

Draw your answer.

What is the same about your models?
What is different?

2

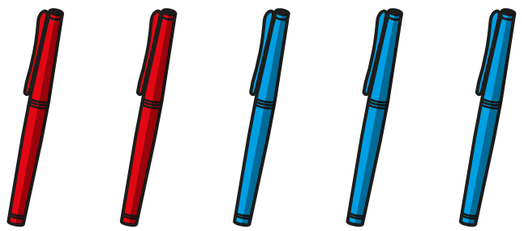

a) Eva has 2 red pens and 3 blue pens.

How many pens does Eva have? 5

b)

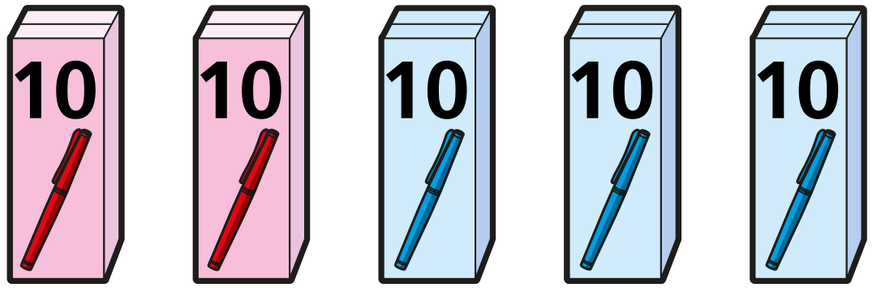

Tommy has 20 red pens and 30 blue pens.

How many pens does Tommy have? 50

3 Fill in the missing numbers in the related facts.

a) 1 + 2 = 3

10 + 20 = 30

b) 7 + 2 = 9

70 + 20 = 90

c) 4 + 6 = 10

40 + 60 = 100

© White Rose Maths 2019

d) 1 + 8 = 9

80 + 10 = 90

e) 3 + 4 = 7

30 + 40 = 70

f) 8 + 0 = 8

0 + 80 = 80

4

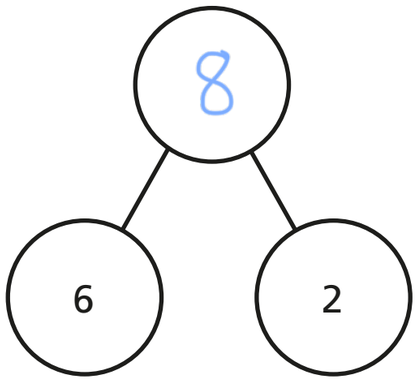

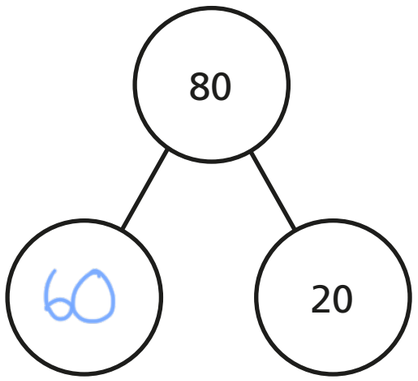

Complete the part-whole models.

5 Fill in the missing numbers in the related facts.

a) 5 – 3 = 2

50 – 30 = 20

b) 7 – 1 = 6

70 – 10 = 60

c) 10 – 6 = 4

100 – 60 = 40

6

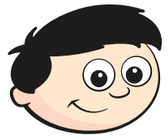

If 3 + 1 = 4,
then 30 + 10 = 400 because
there are two zeros.

Do you agree with Dexter? No

Explain your answer.

30 + 10 = 40 not 400

Base 10: ||| + | = ||||

© White Rose Maths 2019