Year 2
Fractions

Name _____

1 Match the fractions with their names.

$\frac{1}{2}$	One half
$\frac{1}{3}$	One quarter
$\frac{1}{4}$	One third

2 marks

2 Match the fractions with the correct representations.

$\frac{1}{2}$

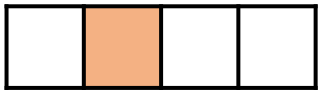

$\frac{1}{3}$

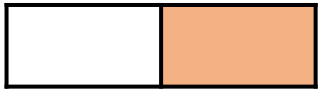

$\frac{1}{4}$

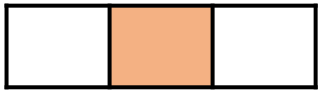

2 marks

3 Tick the images that show $\frac{1}{3}$

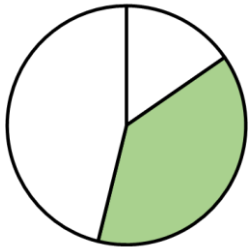

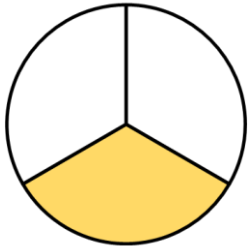

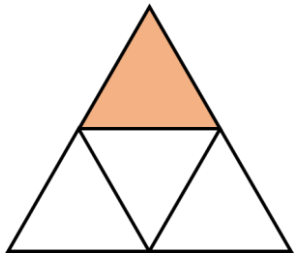

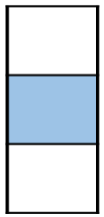

2 marks

4

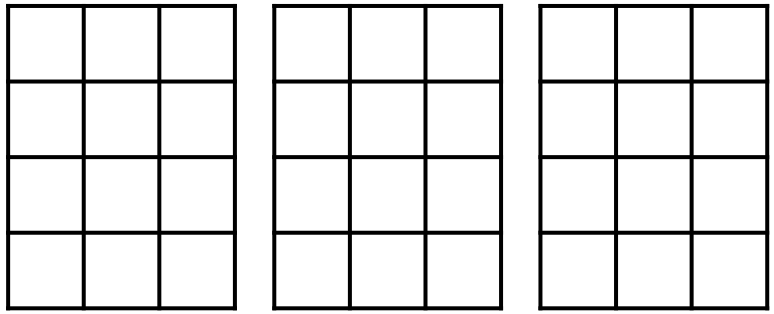

Shade the fractions on the grids given.

$\frac{1}{2}$ $\frac{1}{3}$ $\frac{1}{4}$

3 marks

5

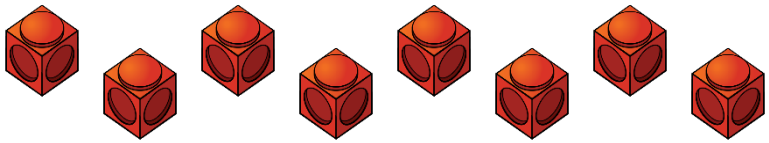

Here are some cubes.

Whitney takes $\frac{1}{2}$ of the cubes.

How many cubes does Whitney take?

_____ cubes

1 mark

Ron takes $\frac{1}{4}$ of the cubes.

How many cubes does Ron take?

_____ cubes

1 mark

6

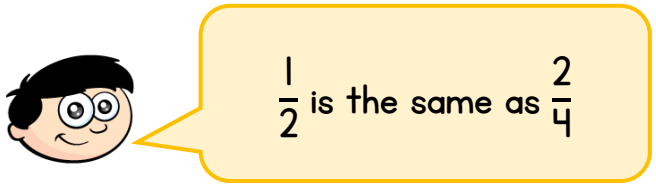

Dexter says,

Do you agree?

Explain your answer.

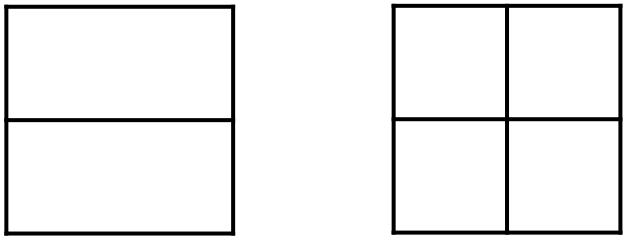

You can shade the grids to help you.

1 mark

Circle how confident you feel with fractions.

1	2	3	4	5
Not confident				Very confident